Name: _____

Complete Number line	Write out Addition
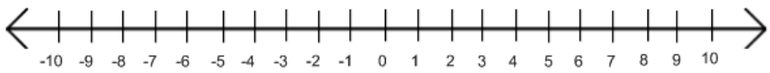	
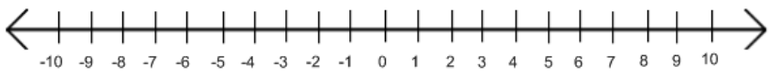	
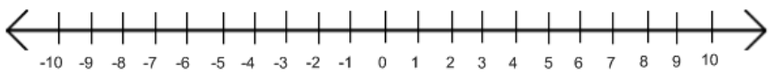	
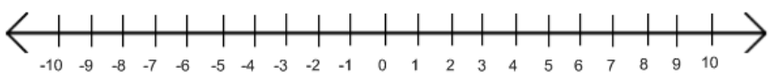	
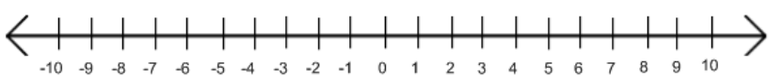	
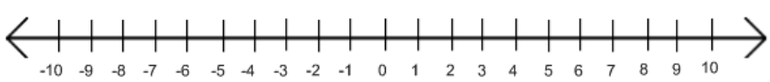	
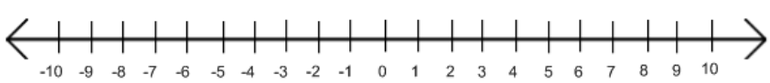	
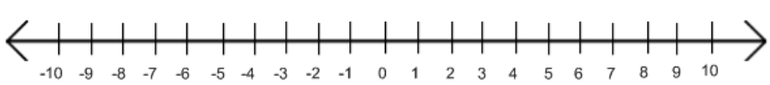	
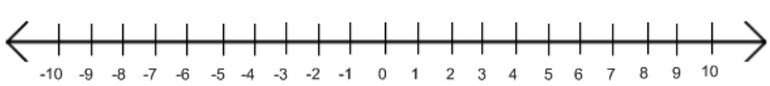	

	Find Addition Sentence
Paste number line here	
Paste number line here	
Paste number line here	
Paste number line here	
Paste number line here	
Paste number line here	
Paste number line here	
Paste number line here	

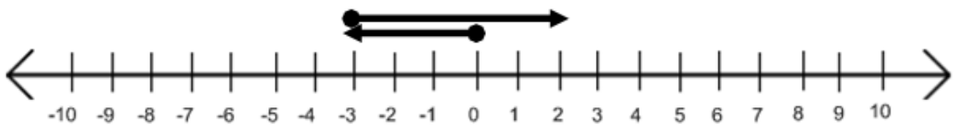

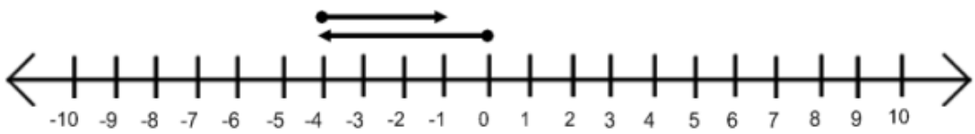

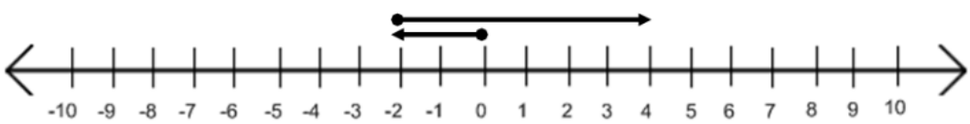

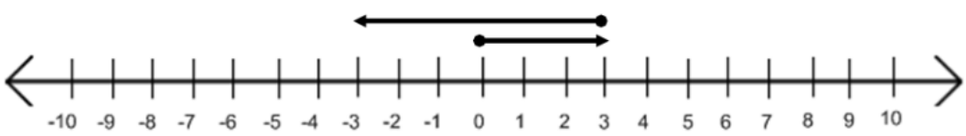

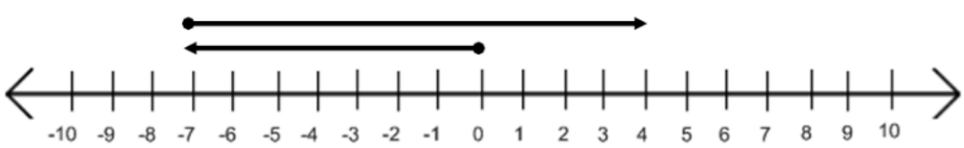

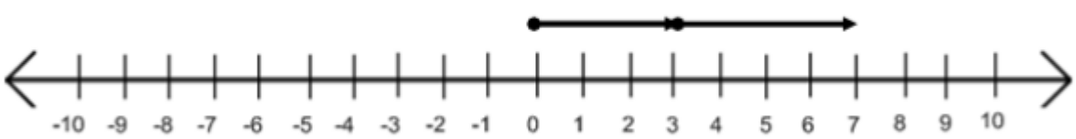

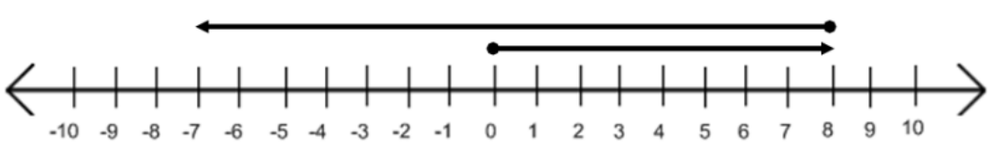

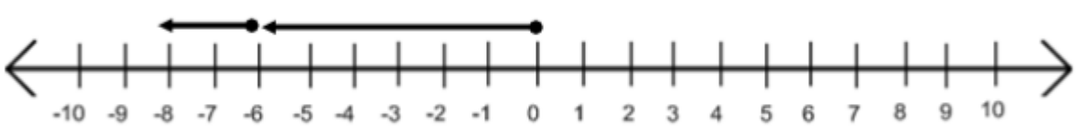

(-3) + (+4)	(-5) + (+4)	(+3) + (-7)	(-3) + (-4)
(+2) + (-8)	(-1) + (+9)	(-3) + (-4)	(+7) + (+1)
(-6) + (+4)			